STATION 1
Which of these animals did NOT live in the Devonian Period ?

A B C D E F

Name the Phylum _____ and Class _____

Name the animal that is a vertebrate _____

Which animal is most closely related to an insect ?

Name the Phyllum _____ and Genus _____

BONUS – Name the other three not used in above questions:

_____ _____ _____

STATION 2 Name the two animals living together. Be as specific as you can about their names.

The dominant animal is: _____

The secondary animal is: _____

TRUE or FALSE: Both organisms are filter feeders.

TRUE or FALSE: One of these organisms is pelagic.

TRUE or FALSE: These are deep water marine species.

Which organism is more closely related to a jellyfish ?

_____ Why is this ? _____

STATION 3
Identify the Class of Each animal

A. _____ C. _____

B. _____ D. _____

Which is not from the same phylum as the others A B C D

Which has sutures ? A B C D

Which has an operculum ? A B C D

What is the Genus or Subclass of A _____

B _____ C _____

STATION 4 -- Match terms from each side with the term in the middle. Draw lines to indicate the match.

| | | |
|---|---|---|
| Nematocysts | PORIFERA | squid |
| Sutures | ARCHIMEDES | trilobite |
| Osculum | ANTHOZOA | bryozoa |
| Cartilagenous | ARTHROPODA | shark |
| Cephalon | CEPHALOPOD | coral |
| Zooecium | SALACHII | sponge |

Quiz 5 – Jan 15

# Station 1

A

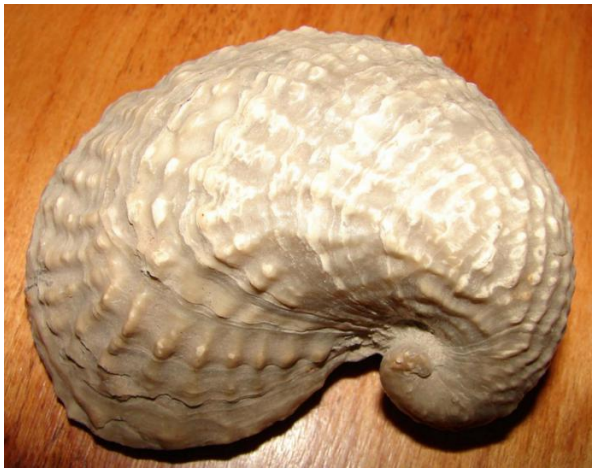

B

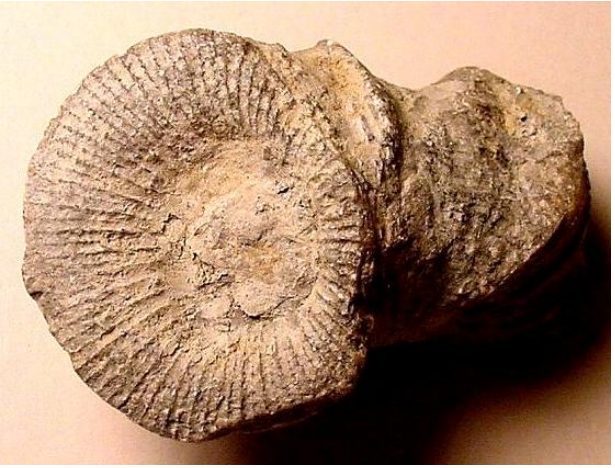

C

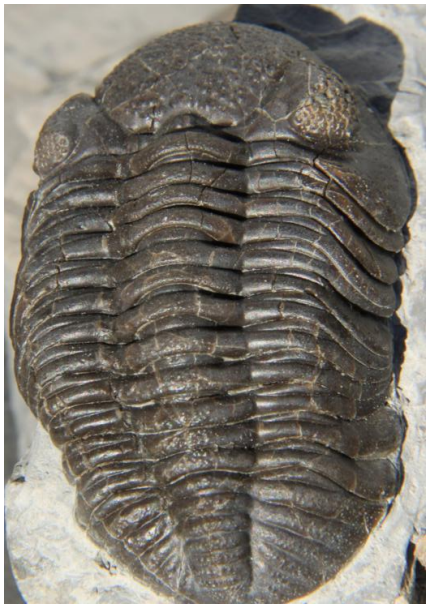

D

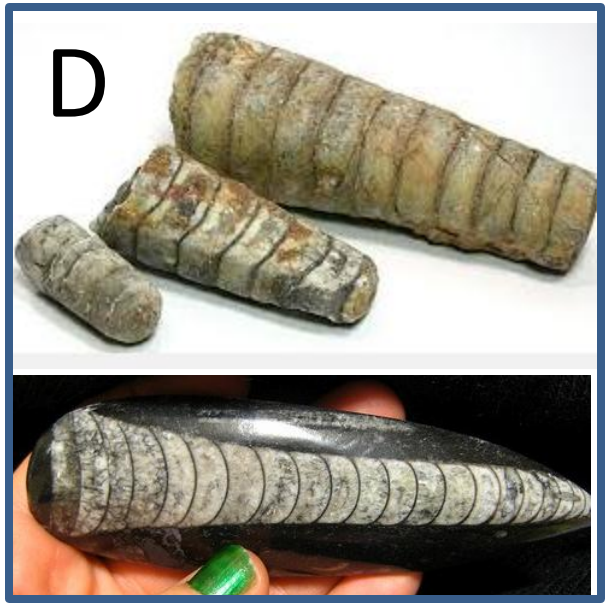

E

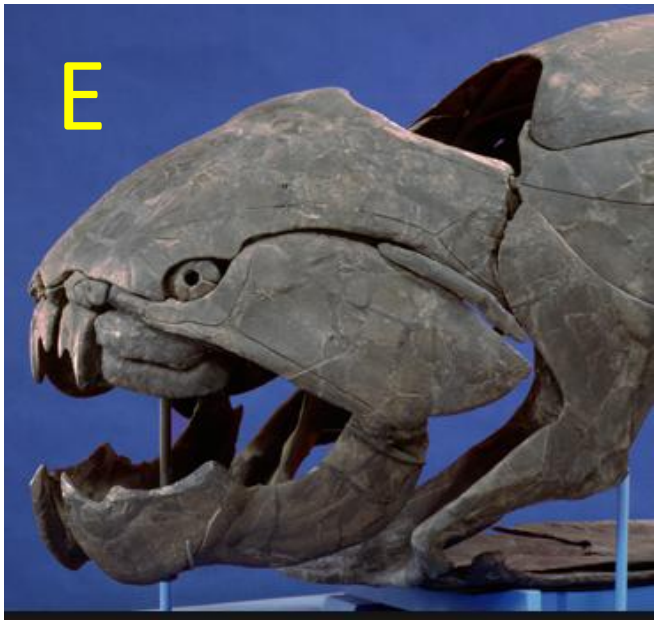

F

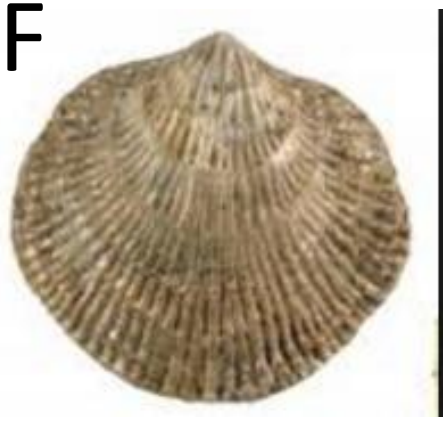

Quiz 5 – Jan 15

# Station 2

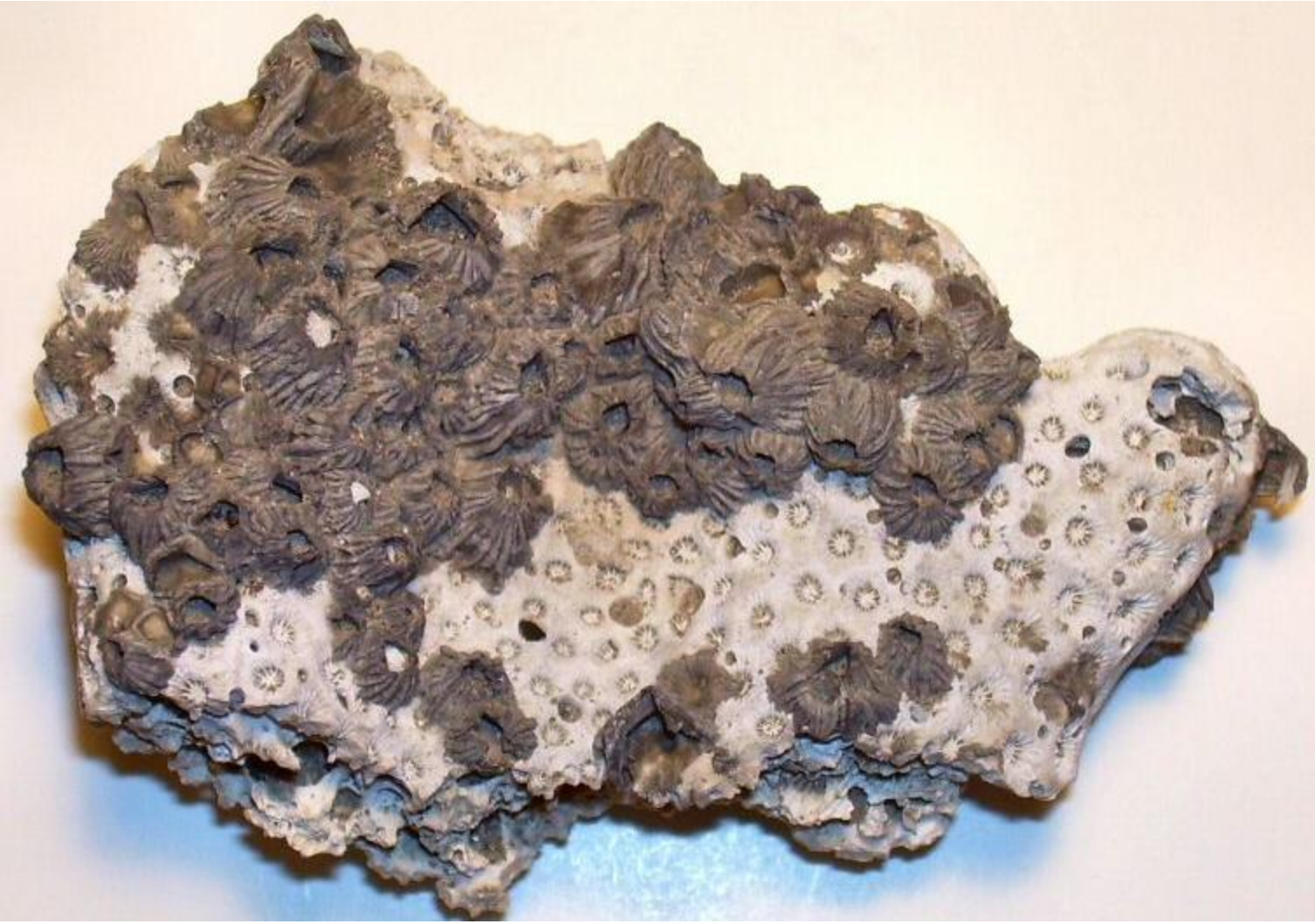

# Station 3

A

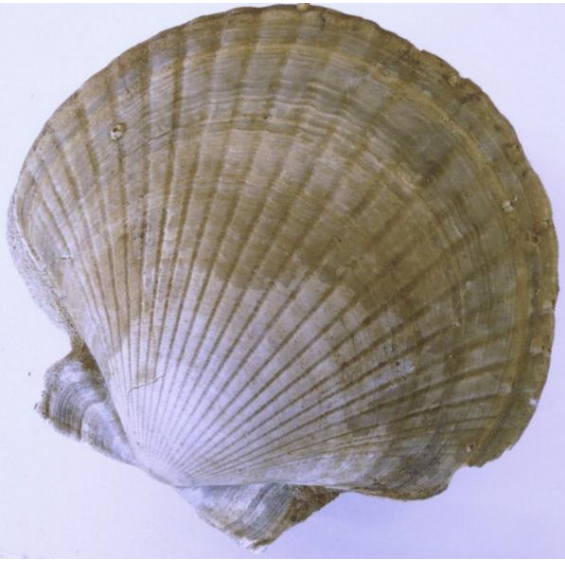

B

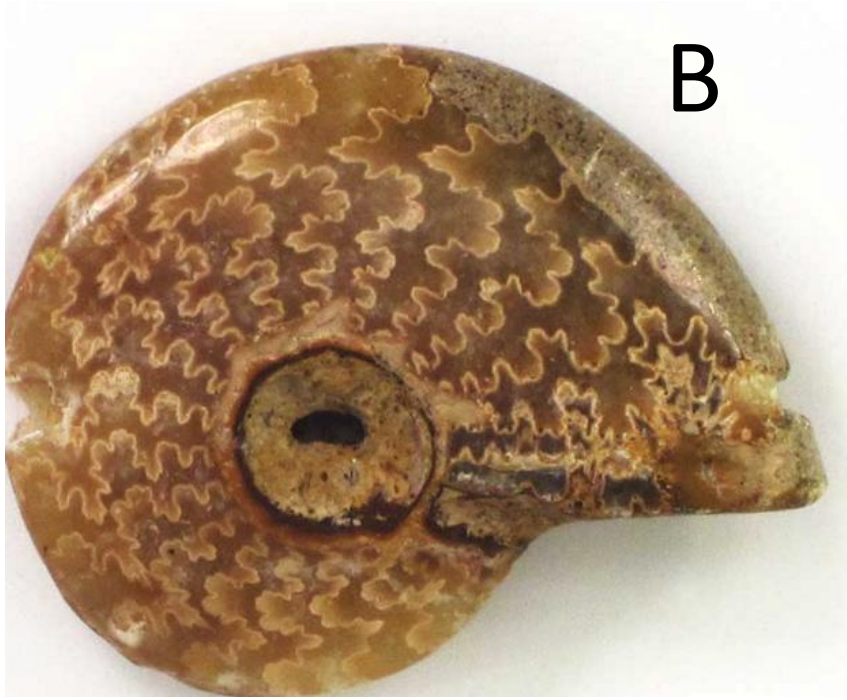

C

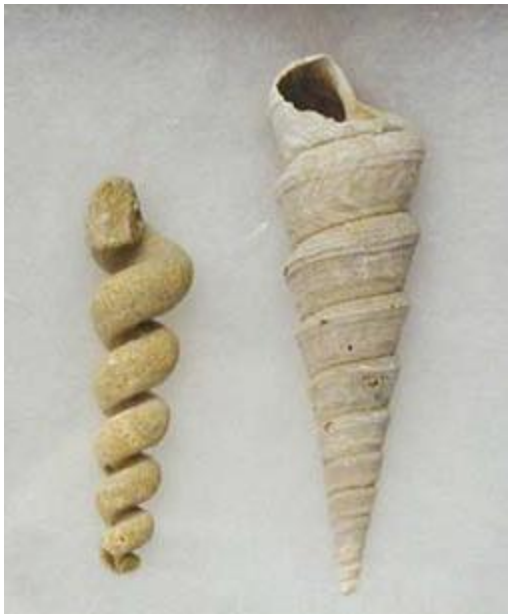

D

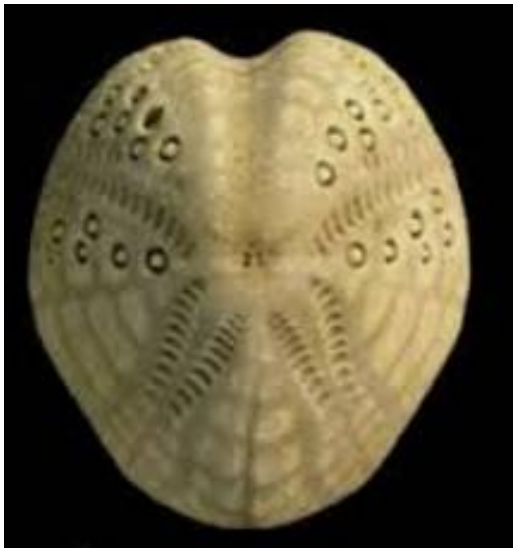

1.

a. Mollusca, BiValvia
b. Dunkleosteus
c. Arthropoda, phacops
d. D-orthoceras
e. B-heliophyllum
f. F-mucrospirifer

2 Anthozoa, Crustacea

a. T
b. F
c. F

d. Jellyfish are in Cnideria phylum

3.

A. Bivalvia
B. Cephalopod
C. Gastropod
D. Echinoidea (sea urchin)

D is not a Mollusca
Ammonites (B) have sutures
Turritella have operculum

A. Pecten
B. Ammonoidea
C. Turritella